LADY FLORENCE CONVENT SCHOOL
SUMMER HOLIDAY HOME WORK
SESSION -2022 -23
CLASS-5

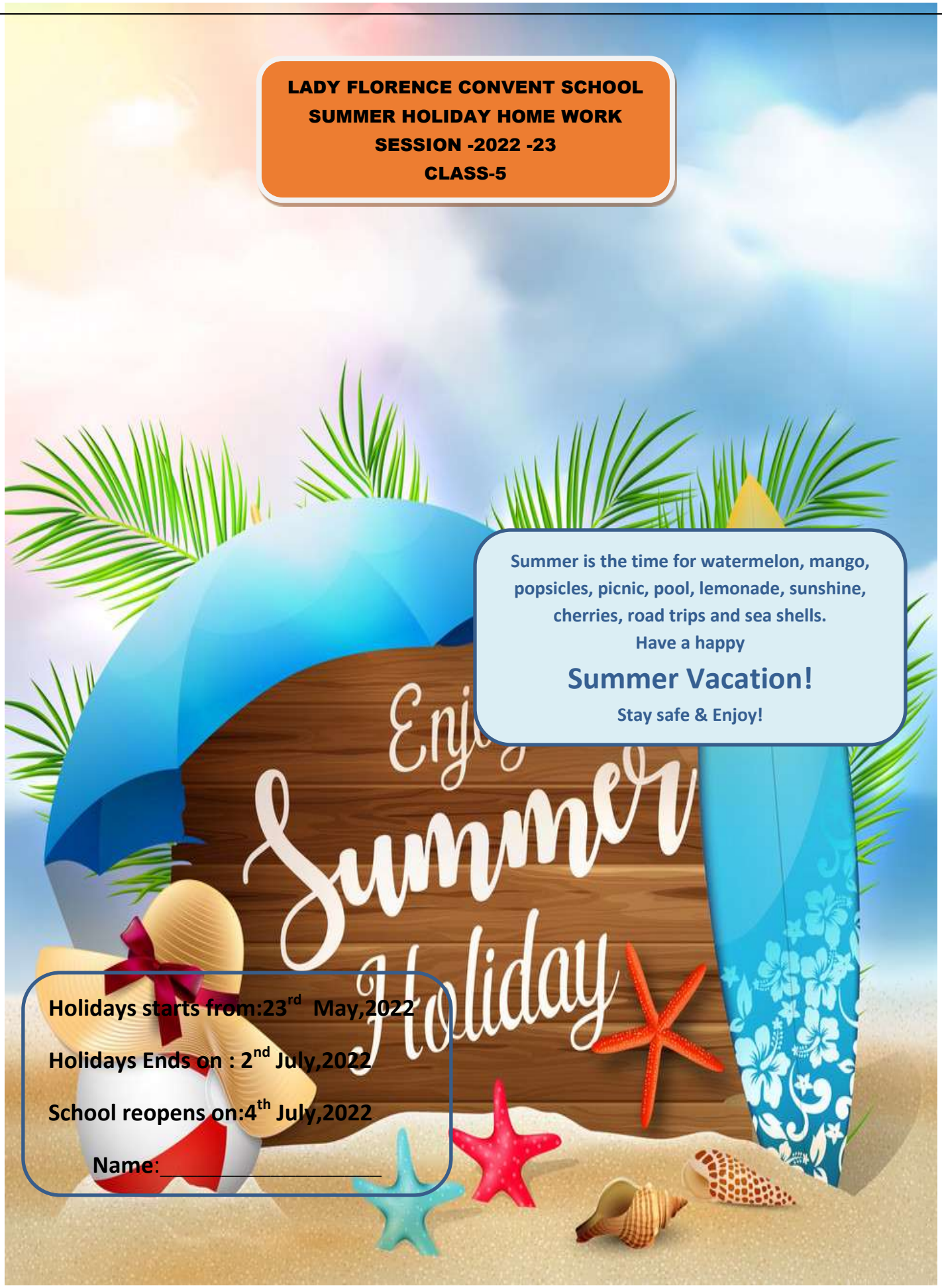

Summer is the time for watermelon, mango, popsicles, picnic, pool, lemonade, sunshine, cherries, road trips and sea shells.
Have a happy

Summer Vacation!

Stay safe & Enjoy!

Holidays starts from:23rd May,2022

Holidays Ends on : 2nd July,2022

School reopens on:4th July,2022

Name:_____

“Open your heart & listen to the music of vivid sounds that touch your ears & nerves”

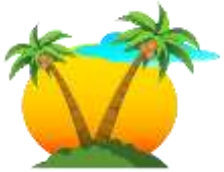

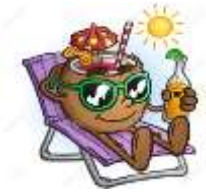

Be Reflective – Follow Them:

Instructions to be followed

Complete your work with honesty & neatness.
Use a place with good light, low temperature & proper sitting to accomplish your task.
Use separate notebooks for each subject.
***Always keep a dictionary near you*.**
Writing is important so complete a page daily in a separate note book. (both English & hindi)
Enrich yourself with new words & resources.
It's hot outside so inculcate laughter physical activities in your daily schedule.
Practice Mindfulness, calming yoga, simple breathing exercises & laughter therapies at home.
Make a *Mirror friend*
Sing songs & *practice humming* for better vocals.
Sanitize your place & your things before using them.
Read a story to your younger brothers & sisters.
Learn one vocational skill in these holidays.
Try to talk in English with your parents, neighbours & friends.
Say a good night prayer with your parents.
Clean the work area after completing the activity.
Look at the clock and observe the changes in timings and try to read the time.
Keep God before everything & share your dreams with him.
Plant a tree and give water to it daily.
Put water and some grains for the birds outside.
Save water and electricity.
Segregate kitchen waste as dry and wet garbage.
Go for long walks in a park or garden with your family and friends
***Everyday remembers to tell them this one line- Thank you Mumma thank you papa for everything*.**
Contribute to save our precious environment. Minimize the wastage of resources like water, fuel and electricity.
Remember your holiday homework is marked & consist of grades so do your best.
Submit the homework once the school reopens. Do the holiday homework in separate notebook or beautiful handmade folders.

Be healthy, joyful & knowledgeable!

Important: Revise and practice all the work done class (in the notebooks, books, worksheets etc.) of all subject for the upcoming exams.

SUBJECT - MATHS

Assignment –1

Q 1) Fill in the blanks:

1) 7 is at the _____ place in 79,352.
2) The smallest counting number is _____.
3) The predecessor of the successor of the largest 4 digit number is_____.

Q 2) Write each of the following numbers in words:

1) 95,803
2) 7,99,777

Q 3) Write the following numbers in their expanded form:

1) 17,03,418
2) 6,08,05,710

Q 4) Write the predecessor of each of the following:

1) 69,60,73,873
2) 80,99,99,999

Q 5) Counting by twos , write the numbers from 60,09,898 to 60,09,908.

Q 6) Find the product of the place values of two 4s in thirty four lakh four Hundred sixty.

Q 7) Write the smallest and the greatest numbers of 6 digits using 0,2,9,4 and 8.

Q 8) Use the digits 3,4,8,9,2,7,4,1, and 0 to write the number in both the Systems. Also, write their number names.

Q 9) Write the greatest 8 – digit numbers using three digits only.

Q 10) Explain the difference in the place value of each digit in the number 4,44,44,444.

Assignment – 2

Q1) Fill in the blanks:

1) Thirteen thousand five hundred eighty – six is written as _____.
2) The smallest whole number is _____.
3) The face value of the digit at _____ place is the same as it's place value

Q 2) Find the difference between the place value of :

1) Two eights in 8,90,853.
2) Two fours in 60,474.
3) Two sevens in 17,479.

Q 3) Counting by fives, write the numbers from

1) 8723 to 8743.
2) 15919 to 15930.

Q 4) Write the successor of each of the following numbers:

1) 69,60,73,876
2) 4,79,83,979

Q 5) Counting by thousands, write the numbers from 16,69,310 to 16,73,310.

Q 6) Arun's start up company is doing well and in the first year itself, it has Made a turnover Worth rupees eight crore thirty - two lakh six thousand. Write the numeral for this amount.

Q 7) Round off the following numbers to the nearest hundred.

1) 45
2) 542
3) 5655
4) 9827

Q 8) Give the approximate of the following numbers to the nearest ten, Hundred and thousand.

1) 783
2) 5887
3) 832
4) 7556

Q 9) Round off the following numbers to the nearest lakh.

1) 7,05,321
2) 98,46,273
3) 89,78,083

Q 10) The population of Delhi in 2018 is projected to be 2,79,28,000. Round off this numbers to the nearest ten lakh.

ACTIVITY TIME

1. Take an old calendar. Cut out any 6-digits from it and paste it in scrapbook. Form the smallest and the greatest 6-digit number using each digit once and write the numbers so formed on.

2. 'Find the age of 10 of your family members/ friends and write them in Roman Numerals in scrapbook.

3.

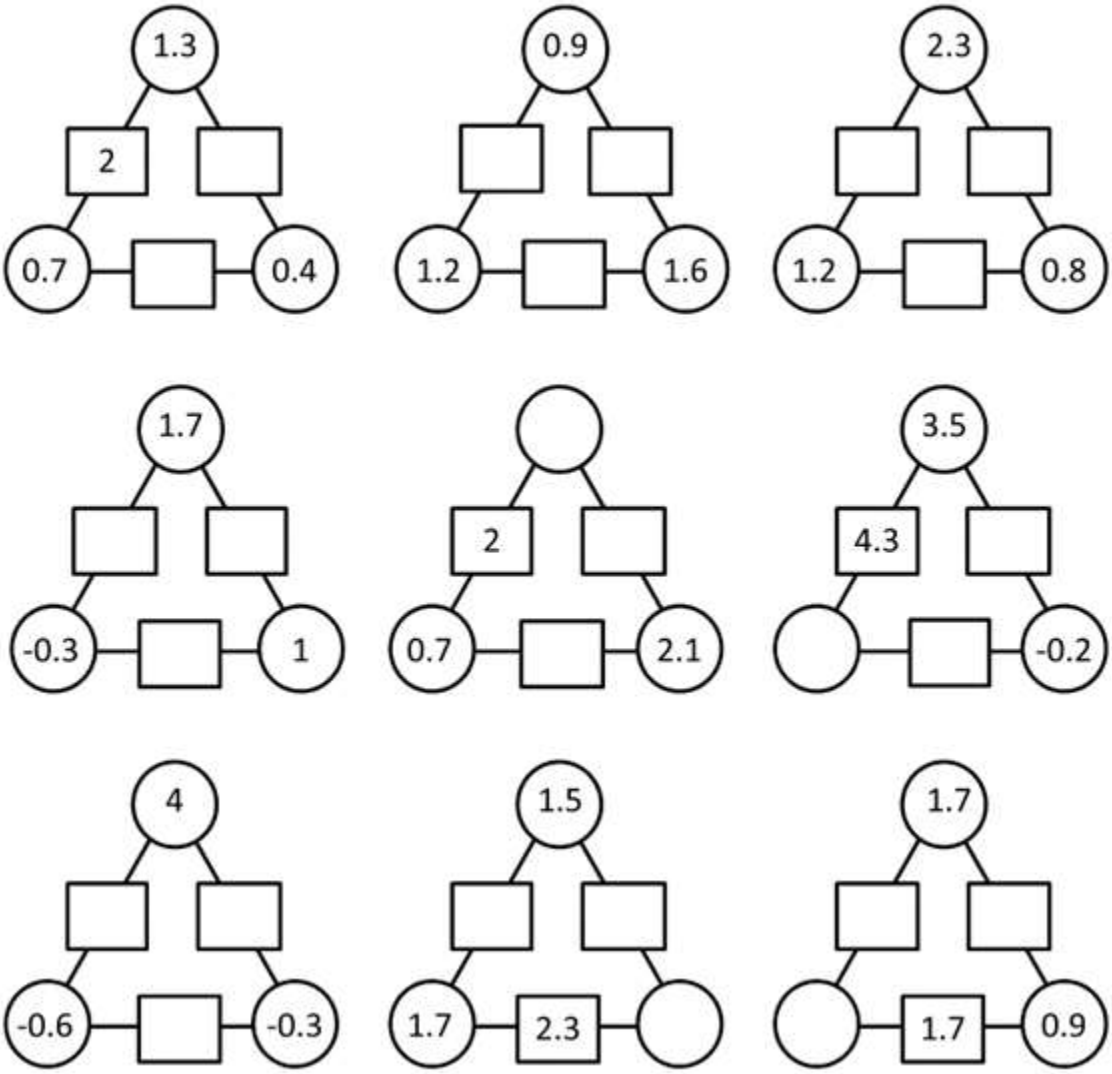

The numbers in the circles added together makes the number in the linking rectangle. Find the missing numbers in this puzzles.

SOCIAL STUDIES
Worksheet-1

Q1. Fill in the blanks with correct answer:

a. India lies in _____ hemisphere.
b. The latitude of Mumbai is _____ degree N.
c. There are total _____ countries in India.
d. _____ color is used to show deep waters.
e. _____ is known as the Wheat basket of the world.

Q2. Find out the answers of the given questions:

a. Why is equator the most important of all the latitudes? Why is it also called the 'Great Circle'?
b. Which hemisphere is the city you live in? Which season are you experiencing now? Why?
c. Why is Earth called the 'blue planet' especially when viewed from space?
d. What is the importance of machines in the farming process in the Prairies?

Q3. Multiple choice questions:

1. The _____ ocean is the largest and the deepest ocean.
a. Pacific Ocean b. Indian Ocean c. Antarctic Ocean

2. A _____is a model of the Earth.
a. map b. globe c. imaginary lines

3. The Prime Meridian passes through a place called _____
a. Macedonia b. Russia c. Greenwich

4. Meridians are also called _____
a. parallels of longitude b. Latitude c. Equator

Q4. Define the following terms:

a. Axis b. Orbit c. Linear Scale d. Equator

Worksheet-2

Q1. Fill in the blanks:

1. Maps showing states and capitals are called _____.
2. _____ is the imaginary lines that lies before the Tropic of Cancer.
3. The meridians of _____ and _____ form the same line.
4. The spinning of the Earth on its axis is called _____
5. The path followed by the Earth around the Sun is called _____

Q2. Answer the following questions:

1. What are the two movements of the Earth?
2. Write four facts about lines of longitude.
3. Name the four main directions? How do maps show directions?

Q3. Defines:

1. North Pole 2.Arctic Circle 3.Atlas 4. Scale of the Map

ACTIVITY TIME:

1. Make a map of your school. Give an index with symbols , signs and colour schemes to help people understand your school and the allotment of space to different classes. (Roll no. __ to __)

2. Draw a globe on a paper and use thin strips to show the important lines of latitudes on the globe. (Roll no. ___ to __)
3. Make a model to show the rotation and revolution of the Earth around the Sun and show how days and night occurs on the Earth.
4. Make a video as a news reporter and communicate with your parents, neighbors and friends to know about their views for Covid-19 and Online classes.

ENGLISH

WORKSHEET 1

1. Read the story and answer the following questions.

   This is the story of a man who thought that he had the right to do whatever he liked. One day, this gentleman was walking along a busy road, spinning his walking-stick round and round in his hand, and was trying to look important. A man walking behind him objected. "You ought not to spin your walking-stick round and round like that!" he said. "I am free to do what I like with my walking-stick," argued the gentleman.
   Of course, you are," said the other man, "but you ought to know that your freedom ends where my nose begins." The story tells us that we can enjoy our rights and our freedom only if they do not interfere with other people's rights and freedom.

A. Answer the following questions.

1) Why was the gentleman on the road moving his walking stick round and round?
2) Who objected to his behaviour?
3) What argument did the gentleman give?
4) Was the other satisfied with argument?
5) What did he say in reply?
6)

B. Complete the following statements with the correct option.

1. The gentleman was walking along a_____

a) Lonely road.
b) Busy road.
c) Narrow road.

2. The gentleman was_____

a) running along the road.
b) disturbing others on the road.
c) spinning his walking-stick round and round.

3. The man who protested was a_____

a) teacher.
b) passer-by.
c) policeman.

C. Write synonyms of the following words, use dictionary.

a) Spinning
b) Interfere

D. Identify the kinds of sentences from the following sentences and write their name against each of them.

a) What are you doing here?
b) Please sit down.
c) Please tell us about the story of the criminal.
d) Are your pens working good?
e) Renu, you should not make mistakes.
f) Stars are shining in the sky.
g) What a nice dress it is!
h) Your father is beating your brother.
i) Children, please come inside the room.
j) Don't shout in the class.

E. Identify the subject and predicate in the following sentences.

a) We must not make a noise in the classroom.
b) They went yesterday by air.
c) Transportation has made our life easier.
d) Fruits and vegetables have gone costly in this lockdown.
e) Amit is very ambitious.

ACTIVITY

A. Prepared a dictionary having minimum five words of each alphabet (take the words from English reader chapter 1-4) with meaning to enhance the vocabulary. Cover it with a beautiful cover and put a bookmark in it with a moral value written on bookmark.
B. Make a chart on the topic Prefix and Suffix. Make it beautiful by pasting colourful pictures.

NOTE-

a) Do revision of all the worksheet of grammar done in class.
b) Revise Chapter 1-4.
c) Write one page handwriting daily in notebook.

WORKSHEET-2

Q1. Read the story and answer the following questions.

At this stage of civilization, when many nations are brought in to close and vital contact for good and evil, it is essential, as never before, that their gross ignorance of one another should be diminished, that they should begin to understand a little of one another's historical experience and resulting mentality. It is the fault of the English to expect the people of other countries to react as they do, to political and international situations. Our genuine goodwill and good intentions are often brought to nothing because we expect other people to be like us. This would be corrected if we knew the history, not necessarily in detail but in broad outlines, of the social and political conditions which have given to each nation its present character.

1) According to the author of Mentality' of a nation is mainly a product of it's

a) present character
b) international position
c) politics
d) history

2) The character of a nation is the result of its
a) gross ignorance
b) cultural heritage
c) socio-political conditions
d) mentality
3) The need for a greater understanding between nations
a) Is more today than ever before
b) as always there
c) is no longer there
d) will always be there

4) Englishmen like others to react to political situations like.
a) Others
b) Us
c) Themselves
d) Each other's
5) According to the author his countrymen should.
a) read the story of other nations
b) not react to other actions
c) have a better understanding of other nations
d) have vital contacts with other nations

Q2. Put the words in brackets in the appropriate form (use prefixes or suffixes):

a) He was acting in a very ……..Way. (child)
b) She looked …… .She started to cry. (happy)
c) He passed his exam. He was …… for the second time. (succeed)
d) The team that he supported was able to win the …….. . (Champion)
e) I couldn't find any …… In his theory. (weak)
f) He wants to be a …… When he grows up. (mathematics)
g) There were only a ……..Of people at the match. (hand)
h) The road was too narrow, so they had to ……. It. (wide)
i) I think that you should ……. your decision. It may not be the best thing to do. (consider)
j) You need a ……. of motivation, organization and hard work to realize your dreams. (combine)

Q3. In each of the following sentences identify the subject and the predicate.

1. A rolling stone gathers no moss.
2. Borrowed garments never fit well.
3. She has been to all the continents.
4. A barking dog seldom bites.
5. On the top of the hill lives a hermit.
6. You never cease to amaze me.
7. We should profit from our experience.
8. Suddenly one of the wheels came off.
9. A dark figure appeared in the hallway.
10. Someone rose to speak.

Q4. Read the following sentences and state whether they are declarative, interrogative, imperative and exclamatory.

1. When are you leaving for Mumbai?
2. I have not heard anything from them.
3. How intelligent he is!
4. May God bless you!
5. How careless you are!
6. Can you lend me your pen?
7. Ramesh is an intelligent boy.
8. Raveena is my best friend.
9. We are excited about this opportunity.
10. Get lost.

Q5. . Fill in the blanks with suitable nouns using the box given below.

(England, William Shakespeare, glass, kittens, Hive, crowd, Ravi, litter, Carrom, silence, swarm, robbers, Gang, hockey, anger, sympathy)

1. The _____ listened in silence.
2. A _____ of bees flew out of the
3. _____ was one of the greatest poets of _____.
4. Give _____ a _____ of water.
5. A _____ of _____ was arrested yesterday.
6. A _____ of _____ are playing in the garden.
7. _____ is the national game of India.
8. I like playing indoor games like _____
9. The teacher shouted in _____ when she saw the poor attendance.
10. He has no _____ for the beggars.

ACTIVITY

C. Make a project on any two of the below topic
    1. Noun and its kind
    2. Adjectives
    3. Pronouns
    4. Tenses

<u>NOTE-</u>

a) Do revision of all the worksheet of grammar done in class.
b) Revise Chapter 1-4.
c) Write one page handwriting daily in notebook.

SCIENCE

Worksheet-1

Q1. Fill in the blanks:

a. A young plant that grows out of a seed is called .....

b. Supplying water to crops regularly is known as .....

c. ..... is caused by the lack of iodine.

d. Typhoid is caused by .....

e. ..... is called a universal solvent.

Q 2. True / false

a. Tuberculosis is caused by a virus.

b. Night blindness is caused by vitamin A.

c. Water is called a universal liquid.

d. Solid has a definite volume.

e. Burning of paper is a physical change.

Q 3. ANSWER THE FOLLOWING QUESTIONS:

a. Write the various parts of the seed?

b. Define the term germination?

c. What are the functions of water?

d. What are nutrients?

e. What is a chemical change?

4. FUN ACTIVITY;

a. Take a kidney bean and soak it in water and daily note the changes till 20 days on an A4 size sheet.

b. Draw a chart of different types of nutrients with 5 examples of each nutrient.

c. Make a list of 5 solids, liquids, and gases around you each.

Worksheet-2

Q1. FILL IN THE BLANKS

a. Tuberculosis is caused by .....

b. Essential components present in our food are called.....

c. Humans breathe in gas-rich in .....

d. Lack of ..... causes night blindness.

e. Diseases caused by microbes and germs are called .....

Q2. TRUE / FALSE

a. Tuberculosis is caused by a bacteria.

b. Nightblindless is caused by vitamin D.

c. Oil is called a universal liquid.

d. Liquid has a definite volume.

e. Burning of paper is a chemical change.

QUESTION 3. ANSWER THE FOLLOWING QUESTIONS;

a. Why should we not let water stagnate in and around our house?

b. Name the essential components of food?

c. Write the functions of vitamins and protein?

d. What is condensation?

e. What is the difference between chemical and physical change?

4. FUN ACTIVITY;

a. Take a kidney bean and soak it in water and daily note the changes till 20 days on an A4 size sheet.

b. Draw a chart of different types of nutrients with 5 examples of each nutrient.

c. Make a list of 5 solids, liquids, and gases around you each.

हिंदी

प्रश्न 1. सर्वनाम व उसके भेद विषयों पर चित्र सहित चार्ट बनाएं।

प्रश्न 2.

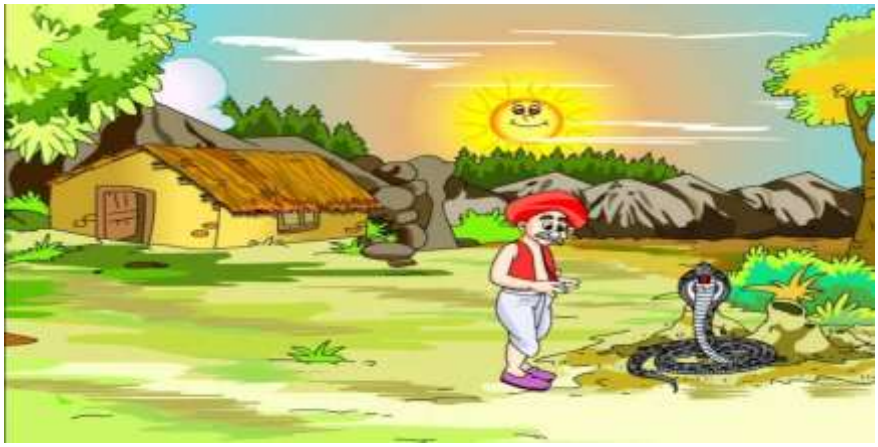

चित्र को देखकर पांच लाइनें लिखिए।

प्रश्न 3. वर्ग पहेली में से सर्वनाम शब्द छांटकर लिखिये ।

तु	म	क	मैं	ल	आ
म	भ	में	रा	श	प
ध	उ	स	ने	द	क
व	ह	ज	ह	म	च

प्रश्न 4.निम्नलिखित शब्दों के विलोम शब्द लिखिए।

क) आना

ख) अंदर

ग) नीचे

घ) अच्छा

ड.) परिश्रम

प्रश्न 5. कोरोना महामारी के समय में आपने किन समस्याओं का सामना किया उनकी एक सूची A-4 शीट पर बनाओ।

प्रश्न 6. किन्ही भी सात भाषाओं के नाम तथा उनकी लिपि A -4 शीट पर लिखिए व किसी एक अपनी पसंद की भाषा की लिपि में अपने बारे में सात लाइन लिखो।

प्रश्न 7 दिए गए अपठित गद्यांश को पढ़कर सही उत्तर लिखिए ।

हमें भारतीय संस्कृति को जीवित रखने की चिंता होनी चाहिए। भारतीय संस्कृति की पहचान बनाए रखने वाले कार्यक्रम टेलीविजन पर दिखाए जाने चाहिए। हमारा समाज उसे स्वीकारेगा जो अच्छा है और समाज के हित का है। शिक्षा द्वारा भी हम विद्यार्थियों को अपनी संस्कृति के प्रति आकर्षित कर सकते हैं। हमारी संस्कृति महान है, हमारी सभ्यता प्राचीन है पर आधुनिकता को अपनाने वाली है।

प्र.१.हमें किसकी चिंता होनी चाहिए ?

उत्तर: _____

प्र.२. टेलीविज़न पर क्या दिखाना चाहिए?

उत्तर - _____

प्र.३.समाज क्या स्वीकारेगा?

उत्तर- _____

प्र.४.हमारी सभ्यता और संस्कृति कैसी है?

उत्तर- _____

संस्कृत

1- निम्न शब्दों के वर्णविच्छेद कीजिए।

क- काक:

ख- नदी

ग- अश्व:

घ- सेवम्

ङ- अन्न

2- पांच पशुओं के नाम संस्कृत में लिखें व चित्र चिपका कर सुंदर चार्ट बनायें।

3-संस्कृत शब्दों सहित वर्णमाला याद करें।

French

Q-1 Avec chaque alphabet donné ci-dessous, écrivez et apprenezcinq mots français avec leur signification en anglais. (With each alphabet given below, write and learn five words in French with their meanings in English.)

i. A iv. M vii P

ii. C v. S viii R

iii. G vi.T

Q2 Calculez et écrivez les nombres en français (Calculate and write the numbers in French.) i. 15 / 3 = ____

ii. 20 *____ = 20

iii. ____ + 4 = 13

iv. 17 - ____ = 9

v. ____ * 3 = 18

vi. 15 - ____ = 8

Q-3 Écrivez le nom et collez l'image de 5 monuments de france sur feuille A4(Write the name and paste pictures of five monuments on A4 sheet .)

Q- 4 Complétez le dialogue. (Complete the dialogue.)

I A : Bonjour

B : _____

A : Je vais bien,Merci et vous ?

B : _____

A : Au revoir !

B : _____

Q-5 Présentez - vous (Write self- introduction in 5-7 lines)

Note: The homework needs to be done in the French notebook. Stick the worksheet or write in the notebook. The worksheet should be done with pencil only.

ACTIVITY

- Write the ways to take care of your environment & write it on A4 size sheet.
- Go online and search for 5 Quotes of greed and five quotes about need & write them on A4 size sheet.
- Did you ever make fun of someone? How did you feel after doing so? Did you realize your mistake and apologize? Share your experience with on A4 size sheet.